NESNE SAYISINI TAHMİN ETME

Aşağıdaki nesnelerin sayısını tahmin ederek ilgili yere yazalım. Daha sonra sayarak gerçek sonucu yazalım.

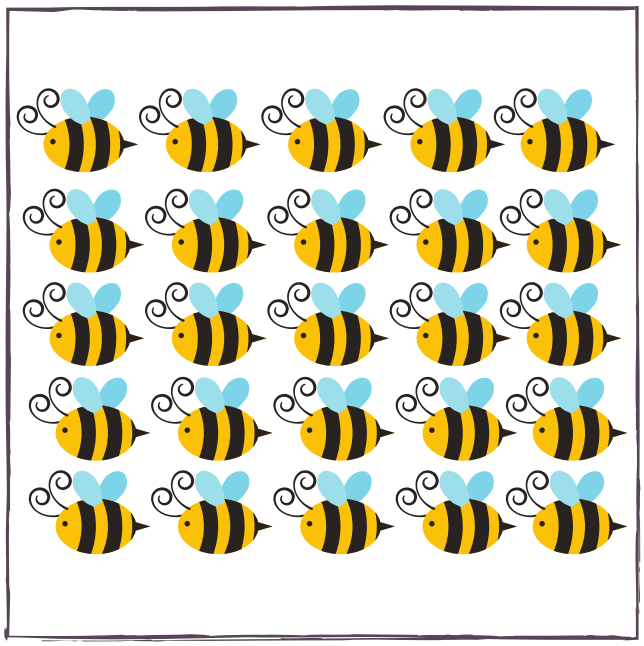

Tahmin Gerçek

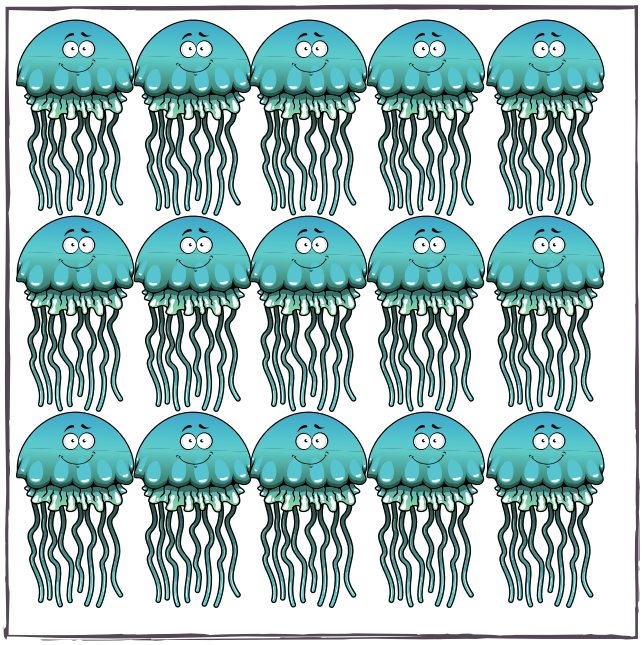

Tahmin Gerçek

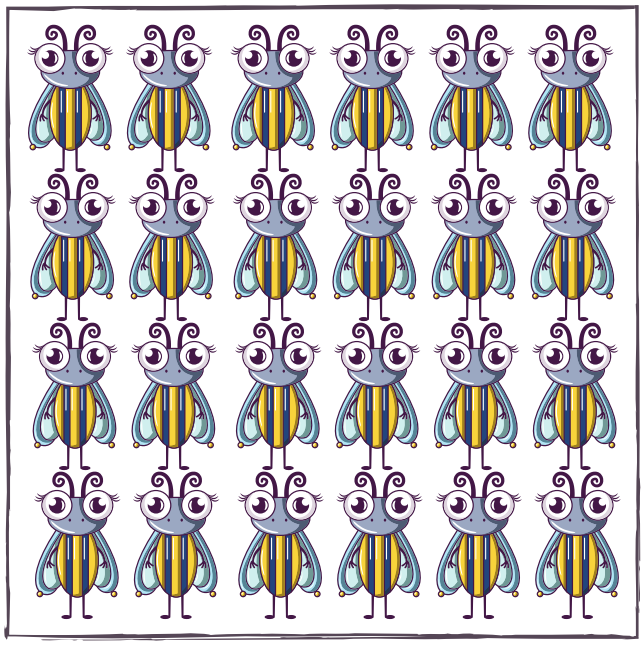

Tahmin Gerçek

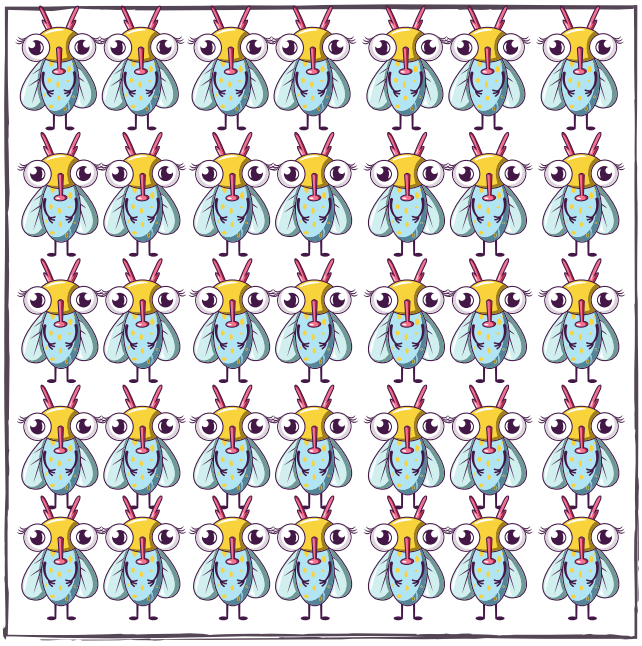

Tahmin Gerçek

Şeref SARIKAYA

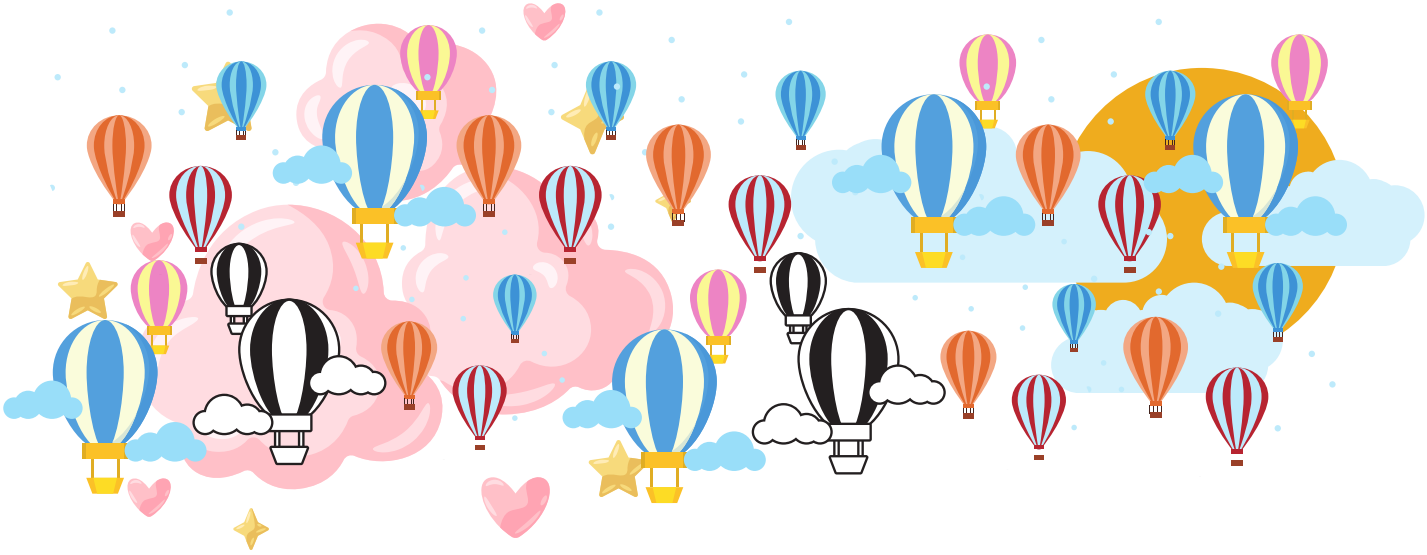

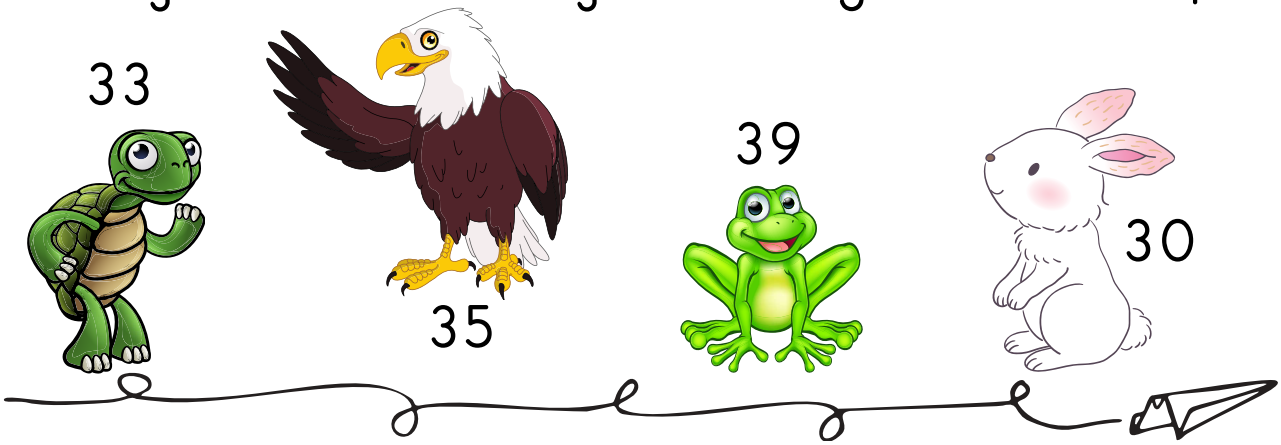

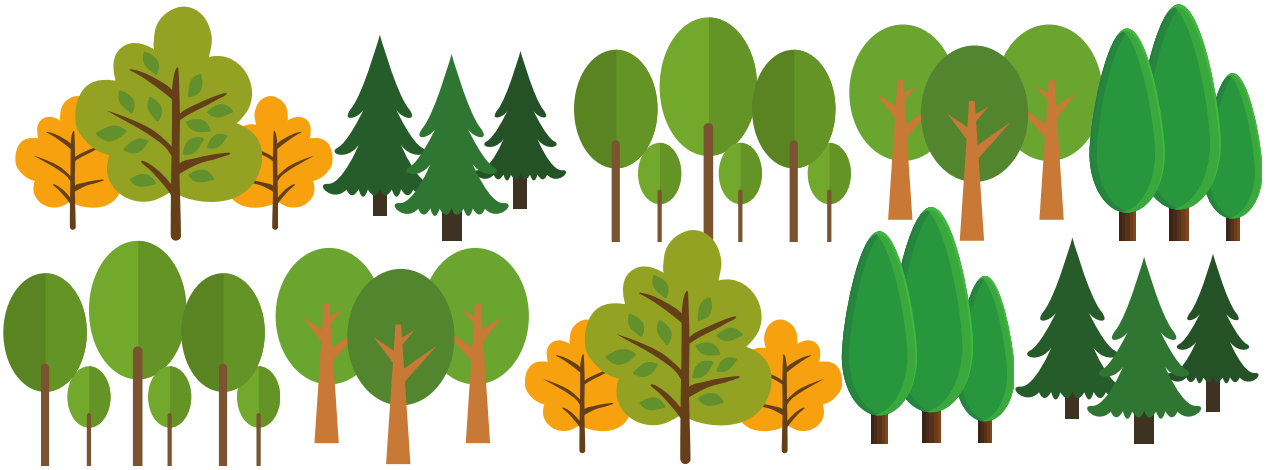

Gökyüzündeki balon sayısını kim doğru tahmin etmiştir?

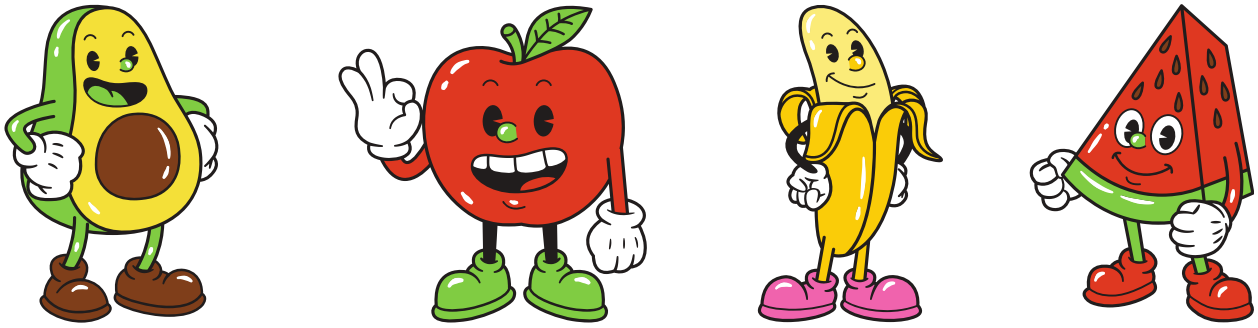

Ormandaki ağaçların sayısına en yakın tahmini kim yapmıştır?

32 41 36 30

Şeref SARIKAYA